Kako će izgledati svaki od kvadrata ako se okrene za 90° udesno? Oboji ih.

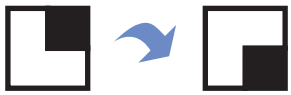

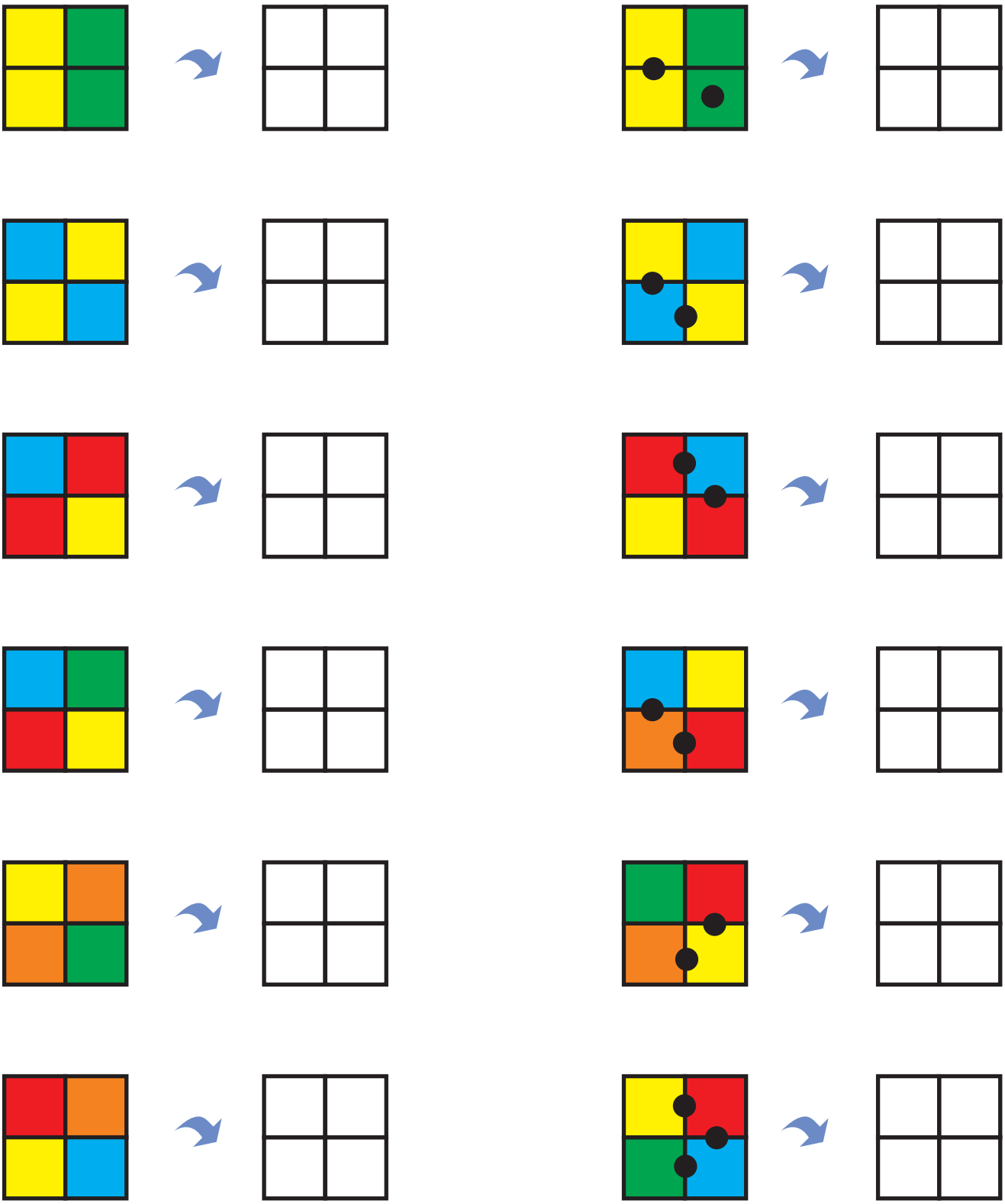

Kako će izgledati svaki od kvadrata ako se okrene za 90° udesno? Oboji ih.

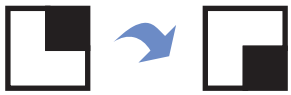

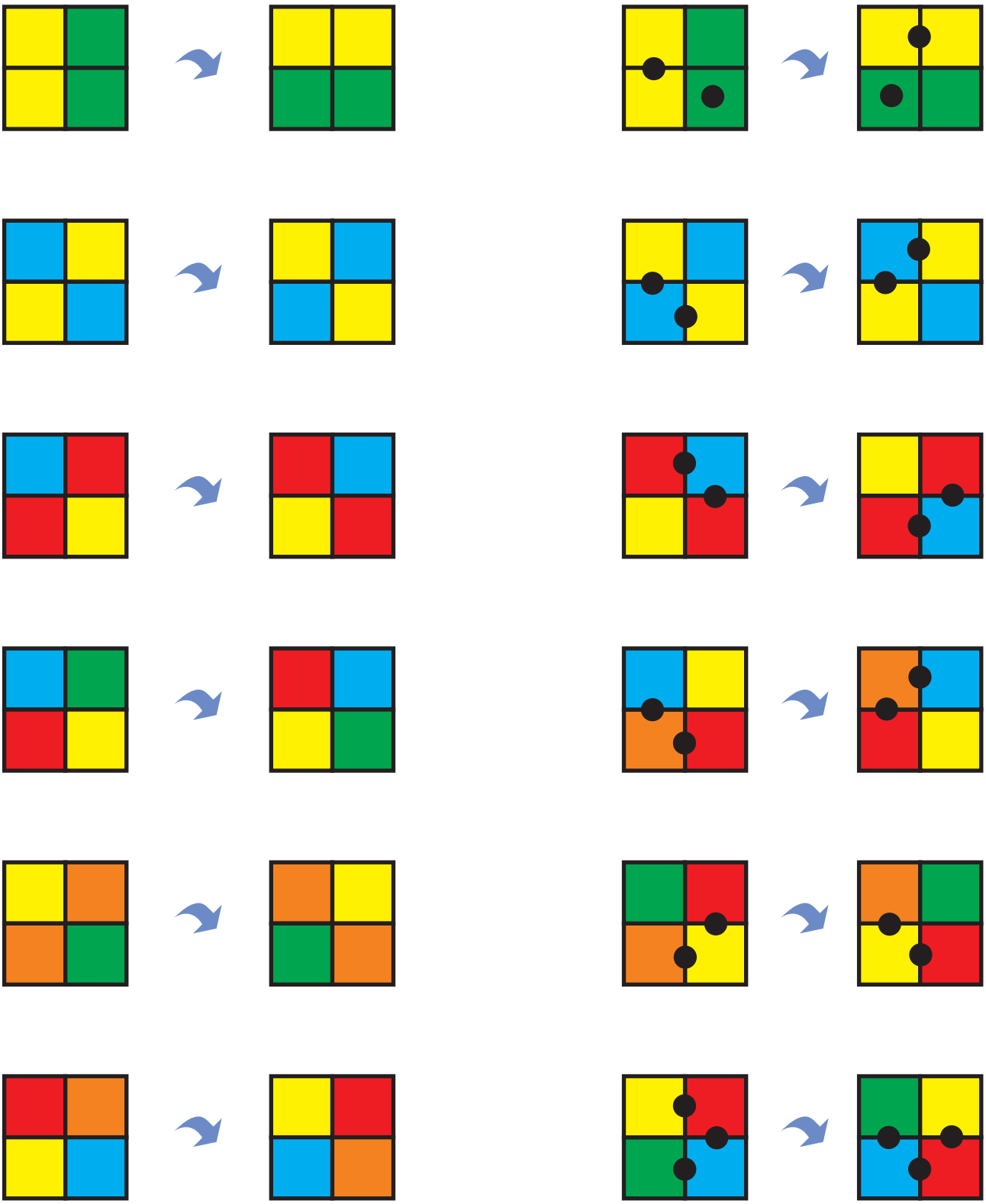